IJDIAS International Journal of Discoveries and Innovations in Applied Sciences

| e-ISSN: 2792-3983 | www.openaccessjournals.eu | Volume: 1 Issue: 6

Calculating the Total Resistance of Some Schemes by Using Kirchhoff's Laws

Nurbek Rayimov

Karshi State University, Faculty of Physics, 4 th year student of Physics Karshi, Uzbekistan

Annotation: This paper presents methods for calculating the resistance of different circuits using Kirchhoff's laws.

Key words: node, entering current, leaving current, contour, D.F (driving force)

In the "Electricity and Magnetism" section of the General Physics course, some difficulties arise in solving problems related to Kirchhoff's laws, especially when calculating the total resistance of some circiuts. In this article, using Kirchoff's laws, especially when calculating the total resistance of some schemes are given. The emphasis is directed for the laws of nodes and the symmetry of drawings.

Before solving the problems, let's take a brief look at Kirchhoff's laws.

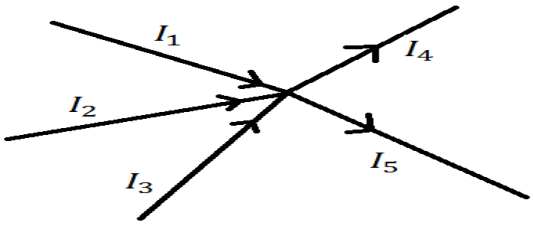

Figure 1. Drawing of Kirchhoff's first law

Kirchhoff's first law: The algebraic sum of the currents entering the node is equal to the algebraic sum of the currents leaving the node.

$$\sum I_k = \sum I_{ch}. \qquad (1)$$

Here I_k - are the currents entering the node, and I_{ch}- are thecurrents leaving the node.

Using figure 1, we can write Kirchhoff's first law as follows:

$$I_1 + I_2 + I_3 = I_4 + I_5. \qquad (2)$$

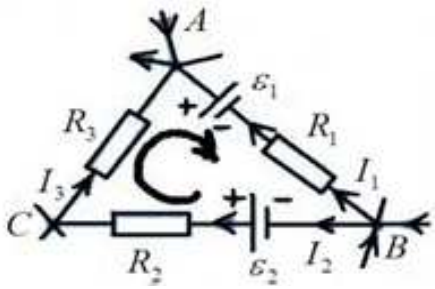

Figure 2. Drawing of Kirchhoff's second law.

Kirchhoff's secondlaw: The algebraic sum of the voltage drops across all resistances (including the internal resistance of the source) as it rotates around any closed circuit in a complex electrical circuit is equal to the algebraic sum of the driving forces of that circuit (D.F)

$$\sum_i I_i R_i = \sum_j \varepsilon_j \ . \qquad (3)$$

The direction of rotation of each contour (clockwise or counterclockwise) is optional. If the pre-selected current direction in the section between the two nodes coincides with the direction of rotation of the circuit, then the voltage drop is positive, if the current direction is opposite to the direction of rotation, the voltage is negative. If the current source is thrown from the negative pole to the positive pole while rotating along the contour, then D.F is considered positive, otherwise D.F is considered negative.

ISSN 2792-3983 (online), Published under Volume: 1 Issue: 6 in November-2021
Copyright (c) 2021 Author (s). This is an open-access article distributed under the terms of Creative Commons Attribution License (CC BY).To view a copy of this license, visit https://creativecommons.org/licenses/by/4.0/

IJDIAS International Journal of Discoveries and Innovations in Applied Sciences

| e-ISSN: 2792-3983 | www.openaccessjournals.eu | Volume: 1 Issue: 6

Using figure 2, we can write Kirchhoff's second law as follows:

$$-I_1R_1 - I_1r_1 + I_2R_2 + I_2r_2 + I_3R_3 = -\varepsilon_1 + \varepsilon_2 \,. \qquad (4)$$

Above we have read Kirchhoff's laws. Below we consider the issues of finding the total resistance of some schemes using these laws.

Problem 1:

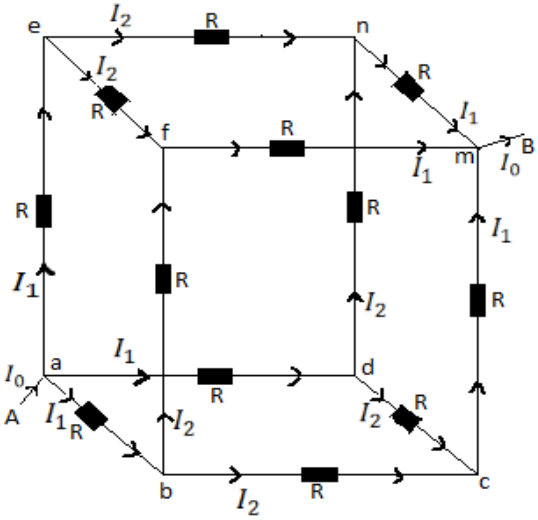

Figure 3 . Drawing of cube.

A resistor is connected to each side of the cube. What is the resistance of a cube when it is connected to a network with ends with large diagonal ends? (figure 3)

Solution: We use the laws of summetry to solve this problem. In Figure 3, a current $\boldsymbol{I_0}$ flows in three directions entering node **a**, the point from point **A** to point **B** is the same for all three directions are the same and equal to $\boldsymbol{I_1}$. Similarly, we use the laws of symmetry for nodes **b**, **d** and **e**. A current $\boldsymbol{I_1}$enters each of these nodes, and the path from these nodes to the node is the same, so the current from each node is the same and equal to $\boldsymbol{I_2}$**.** We now use the inverse of the currents, that is, if the currents coming from node **a** are equal to $\boldsymbol{I_1}$, then the currents coming from node m are also equal to $\boldsymbol{I_1}$**.**

Using Kirchhoff's laws, we write:

For the node **a**: $\boldsymbol{I_0 = 3I_1}$.(5)

For the node **b**: $\boldsymbol{I_0 = 2I_2}$.(6)

For a part of the chain, it is known from Ohm's law:

$$U_{AB} = R_u I_0 \,. \qquad (7)$$

R_u- the fiber resistance of the chain, U_{AB}- the voltage between points A and B.

On the other hand, using Figure 3, we follow an arbitrary path from point A to point B to find the voltage between points A and B. For example, a→b→c→m along the path. The voltage:

ISSN 2792-3983 (online), Published under Volume: 1 Issue: 6 in November-2021
Copyright (c) 2021 Author (s). This is an open-access article distributed under the terms of Creative Commons Attribution License (CC BY).To view a copy of this license, visit https://creativecommons.org/licenses/by/4.0/

IJDIAS International Journal of Discoveries and Innovations in Applied Sciences

| e-ISSN: 2792-3983 | www.openaccessjournals.eu | Volume: 1 Issue: 6

$U_{AB} = I_1R + I_2R + I_1R = 2I_1R + I_2R$. (8)

We equate (7) and (8) and find R_u using (5) and (6)

$R_uI_0 = 2I_1R + I_2R.$

$R_u \cdot 6I_2 = 5I_2R.$

Answer: $\boldsymbol{R_u = \frac{5}{6}R.}$

Problem 2:

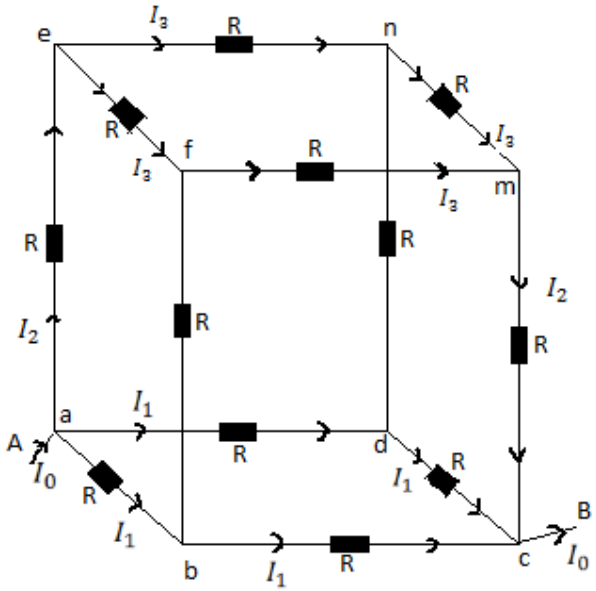

Figure 3 . Drawing of cube.

A resistor is connected to each side of the cube. What is the resistance of the base of the cube when it is connected to the network with its diagonal ends (figure 4).

Solution: From the law of symmetry we write:

1) Since the directions a→d→c and a→b→c are the same, the currents in **ad** and **ab** are the same and equal to $\boldsymbol{I_1}$**.**

2) Since the directionse→n→m→c and e→f→m→care the same, the currents in **en**and **ef** are the same and equal to $\boldsymbol{I_2}$**.**

Using the reverse direction of the currents, we write:

1) If the currents in parts **ad** and **ab**from node **a** are equal to $\boldsymbol{I_1}$, then the currents in parts **bc** and **dc,** which are symmetrical to parts **ad** and **ab** entering node **c**, are also equal to $\boldsymbol{I_1}$.

2) If the current in the **ae** part of the node **a** is equal to the current$\boldsymbol{I_2}$, then the current in the **mc** part, which is symmetrical in the **ae** part, is also equal to $\boldsymbol{I_2}$.

3) If the currents in parts **en** and **ef** from node **e** are equal to$\boldsymbol{I_3}$**,** the currents in parts **nm** and **fm**, which are symmetrical to parts **en** and **ef** entering node **m**, are also equal to $\boldsymbol{I_3}$.

As can be seen from the diagram, no current flows through the **bf** and **nd** parts. That is, we can assume that the resistances in these parts are equal to 0.

For the node **a**: $I_0 = 2I_1 + I_2.$ (9)

For the node **b**: $I_2 = 2I_3.$ (10)

For contour b→f→m→c : $I_3R + I_2R - I_1R = 0$, henceforth

$I_3 + I_2 - I_1 = 0$. (11)

For a part of the chain, it is known from Ohm's law:

ISSN 2792-3983 (online), Published under Volume: 1 Issue: 6 in November-2021
Copyright (c) 2021 Author (s). This is an open-access article distributed under the terms of Creative Commons Attribution License (CC BY).To view a copy of this license, visit https://creativecommons.org/licenses/by/4.0/

$U_{AB} = R_u I_0$. (12)

R_u- the fiber resistance of the chain, U_{AB}- the voltage between points A and B.

On the other hand, using Figure 3, we follow an arbitrary path from point A to point B to find the voltage between points A and B. For example, a→b→c along the path. The voltage:

$U_{AB} = I_1 R + I_1 R = 2I_1 R$. (13)

we equalize (12) and (13) and use (9), (10) and (11) and find R_u.

$R_u I_0 = 2I_1 R.$

$R_u \cdot 8I_3 = 6I_3 R.$

Answer: $\boldsymbol{R_u = \frac{3}{4} R.}$

Using the process of solving the problems discussed above, we can say that the solution is easier to find if we also use Kirchhoff's laws to find the resistance of schemes. In this case, we construct equations using the law of nodes and the laws of contours. We are also required to set the values and directions of the currents correctly. The solution is easier to find when we use the symmetry of the circuit and the inverse of the currents to set the values and directions of the currents.

REFERENCES

1. "Free online course Materials. Physics. MIT. OpenCourseWare." Web. 28 Feb. 2012. <http://ocw.mit.edu/courses/physics/>.
2. "Physics for Engineers and Scientists (Extended Third Edition) [Hardcover]." (9780393926316): Hans C. Ohanian, John T. Market. 28 Feb. 2012. < http://www.amazon.com/Physics-Engineers –Scientists-Extended-Chapter/dp/0393926311>.
3. M.S.Sedrik, "Umumiyfizikakursidanmasalalarto'plami".T., "O'qituvchi",1991.
4. G.A.Bendrikov, B.B.Buxovsev "Fizikadanmasalalar"oliyo'quvyurtlarigakiruvchilaruchun. T., "O'qituvchi",1980
5. V.S.Volkenshteyn, "Umumiyfizikakursidanmasalalarto'plami".T., "O'qituvchi", 1969.
6. S.G. Kalashnikov, "Umumiyfizikakursi ,Elektr". T.,"O'qituvchi", 1979.

ISSN 2792-3983 (online), Published under Volume: 1 Issue: 6 in November-2021
Copyright (c) 2021 Author (s). This is an open-access article distributed under the terms of Creative Commons Attribution License (CC BY).To view a copy of this license, visit https://creativecommons.org/licenses/by/4.0/